Overruled!

Learner Guide

Watch the animation, *Overruled!*, and complete these activities. The animation and an instructor guide are available on iTunes U (search "Math Snacks") and at **mathsnacks.org**

The official for the kingdom who is in charge of measuring made the following table comparing the number of teacher feet to student feet.

Student	Teacher
3	1
5	2
7	5

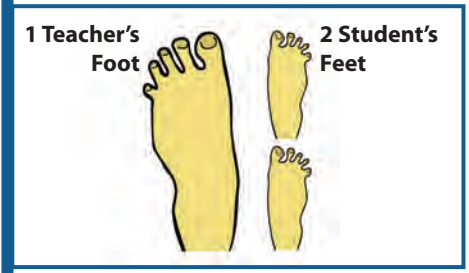

1A. Is the official doing a good job? Why or why not?

_____

_____

_____

B. If the official was doing his job correctly, what would the table look like?

Student	Teacher

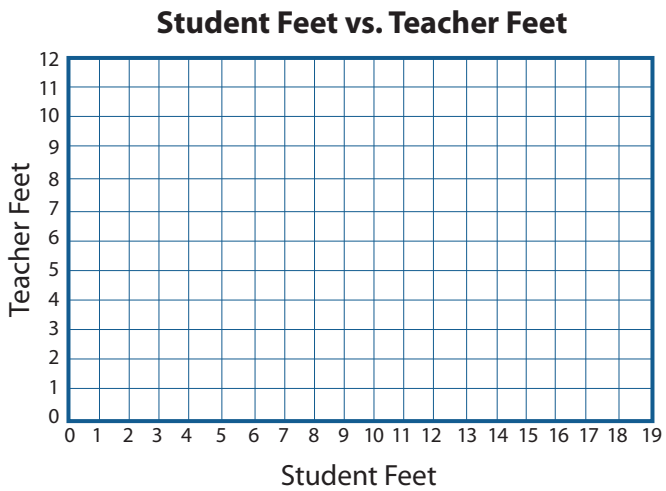

C. Graph your table of foot measurements below.

D. How can you tell if someone is doing a good job of measuring feet?

_____

_____

_____

_____

_____

_____

_____

_____

The queen decided that she wanted a new royal purple banner to fly over the new bridge.

2.

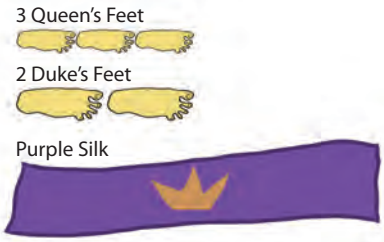

The banner will require 6 queen's feet of purple silk fabric. By looking at the chart, can you tell how many duke's feet of silk will be needed for the banner?

Queen's Feet	Duke's Feet
3	2
4	
6	

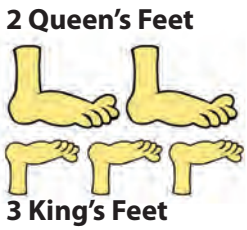

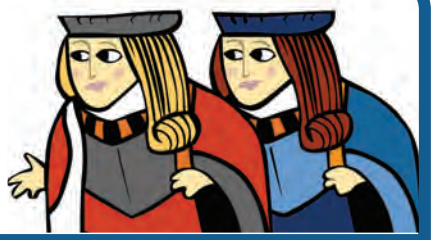

In the fictional kingdoms of Kingopolis and Queentopia, engineers had to convert king's feet to queen's feet, and vice versa, to build a bridge between the two countries. They had to know that 2 queen's feet = 3 king's feet.

3.

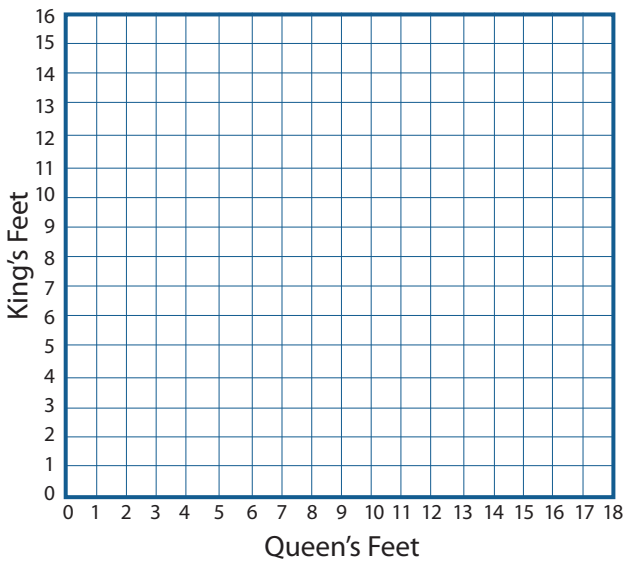

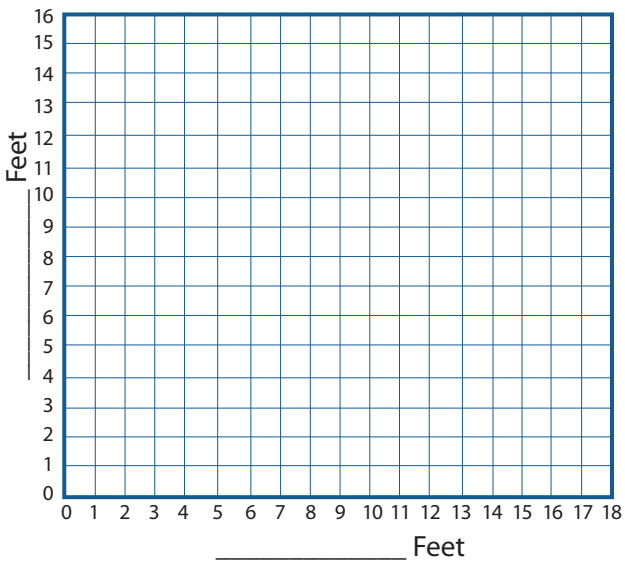

Fill in the graphs and charts so that people in the two kingdoms can easily convert one form of measurement to the other.

Queen's Feet	A. King's Feet
1	
2	3
3	
4	6
5	
10	

King's Feet	B. Queen's Feet
1	
2	
3	2
4	
5	
10	

NM STATE Learning Games Lab

© 2012, NMSU Board of Regents. NMSU is an equal opportunity/affirmative action employer and educator. "Math Snacks" materials were developed with support from the National Science Foundation (0918794). Any opinions, findings, and conclusions or recommendations expressed in this material are those of the author(s) and do not necessarily reflect the views of the National Science Foundation.