Overruled!

View the animation at
http://www.mathsnacks.org

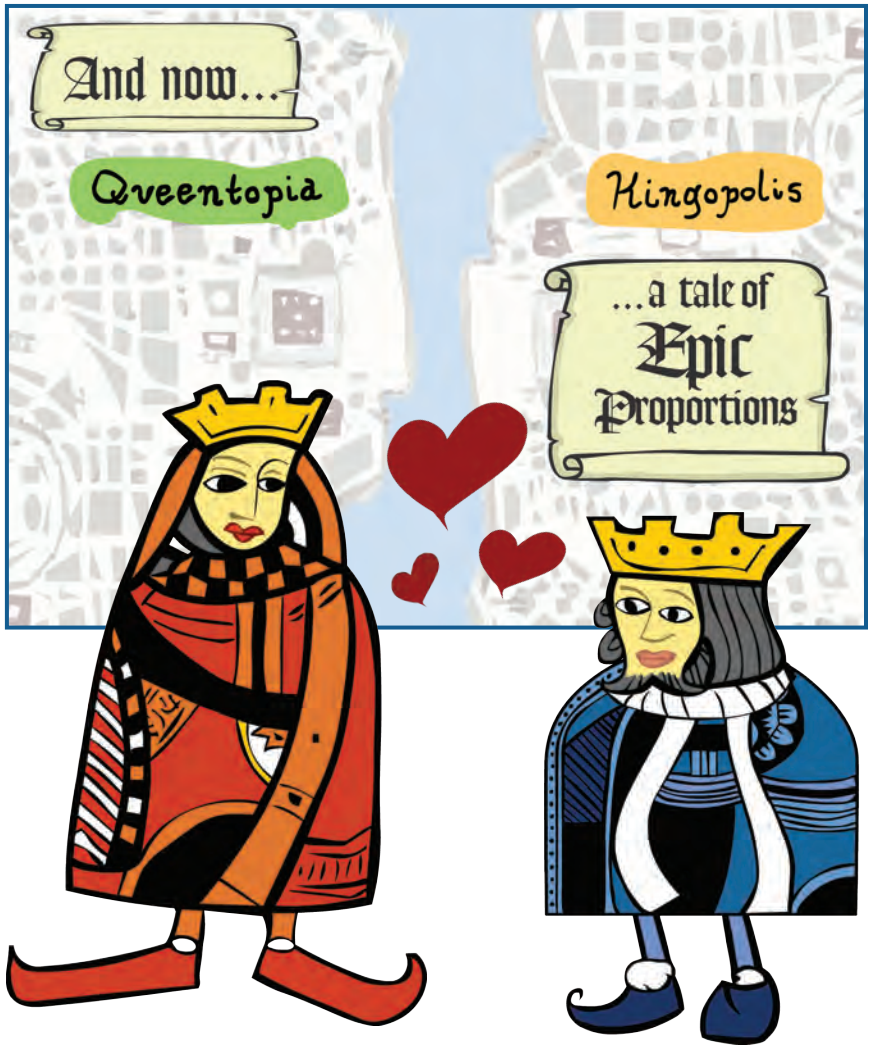

Once upon a time, the king from Kingopolis and the queen from Queentopia fell madly in love and decreed they would marry.

Fold Here

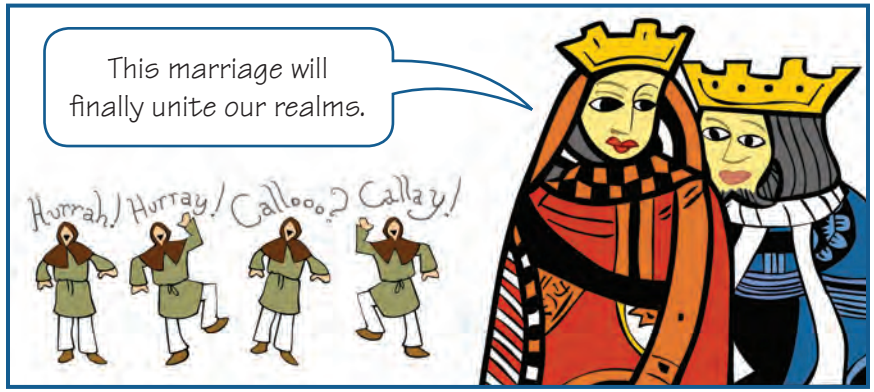

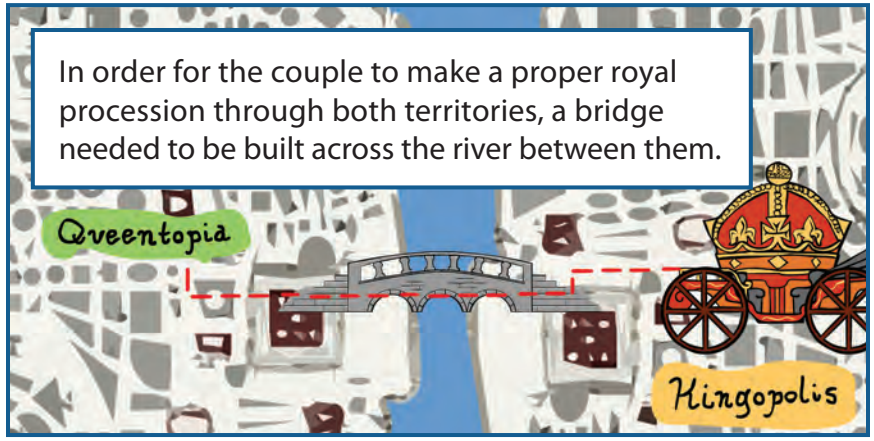

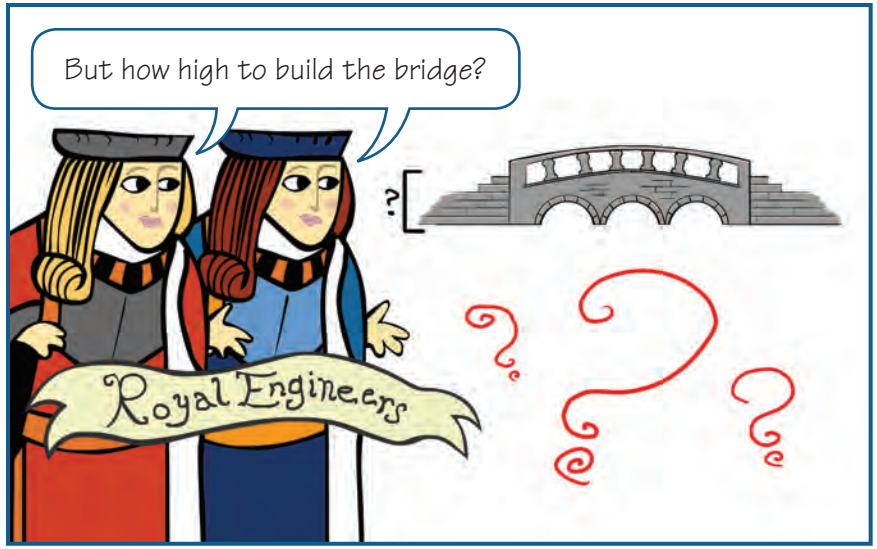

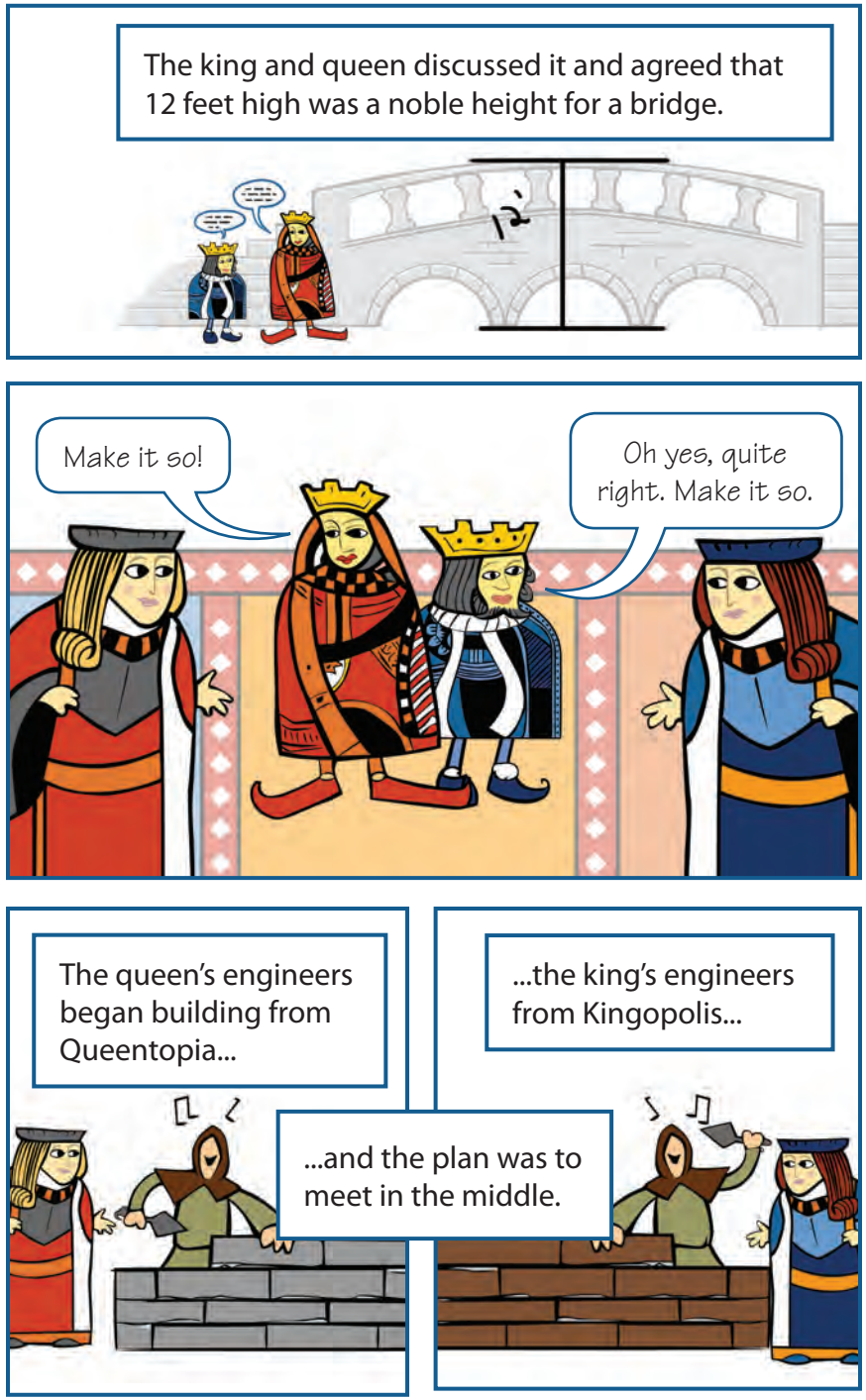
The king and queen discussed it and agreed that 12 feet high was a noble height for a bridge.
12'
Make it so!
Oh yes, quite right. Make it so.
The queen's engineers began building from Queentopia...
...the king's engineers from Kingopolis...
...and the plan was to meet in the middle.

Fold Here

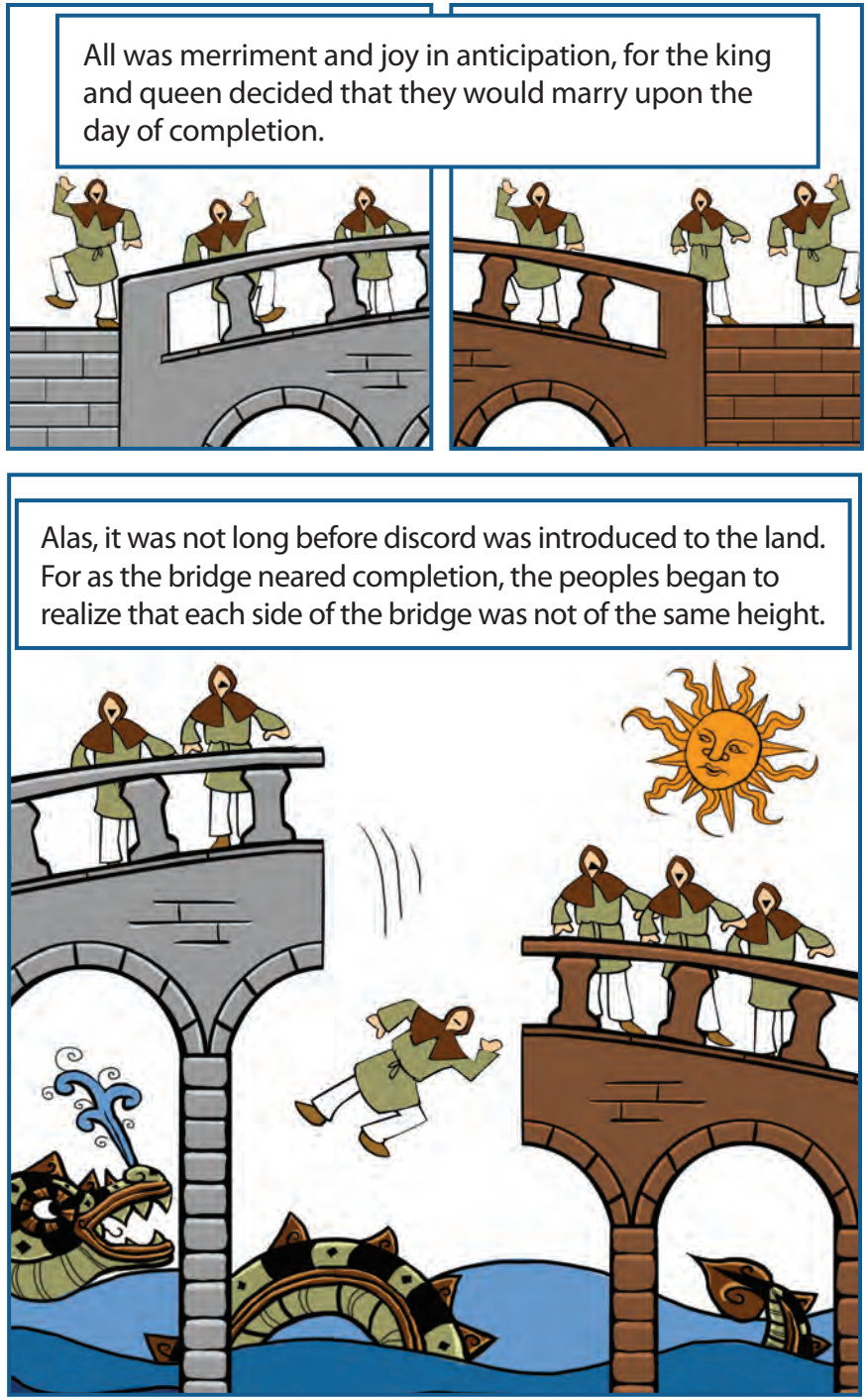
All was merriment and joy in anticipation, for the king and queen decided that they would marry upon the day of completion.
Alas, it was not long before discord was introduced to the land. For as the bridge neared completion, the peoples began to realize that each side of the bridge was not of the same height.

As is usual in these matters, they began to blame each other.

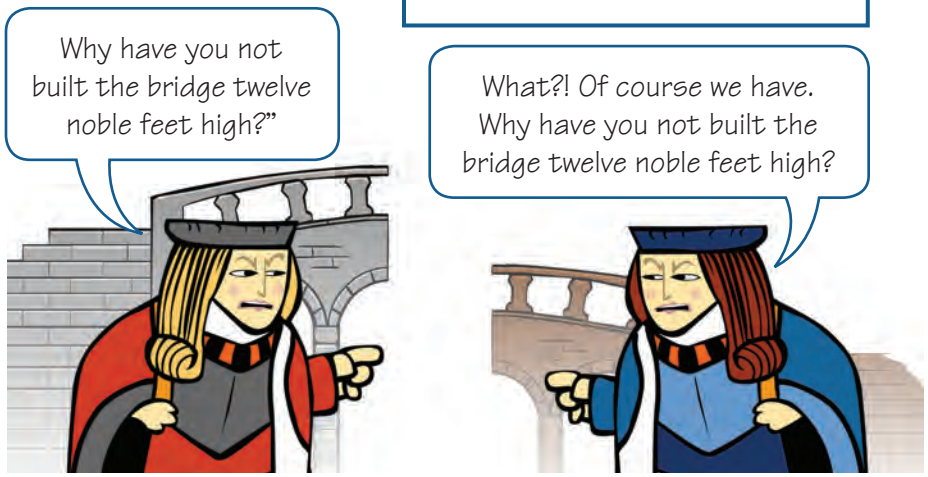

Things went back and forth like this until it got nasty.

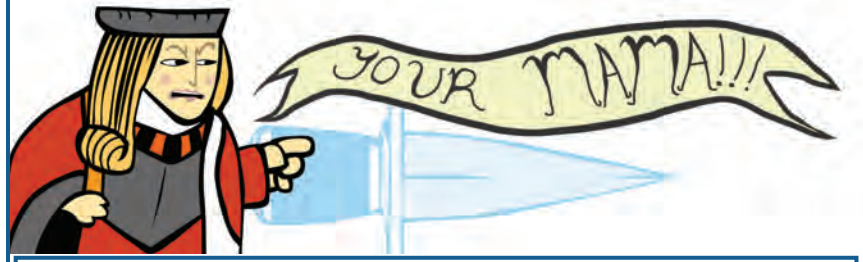

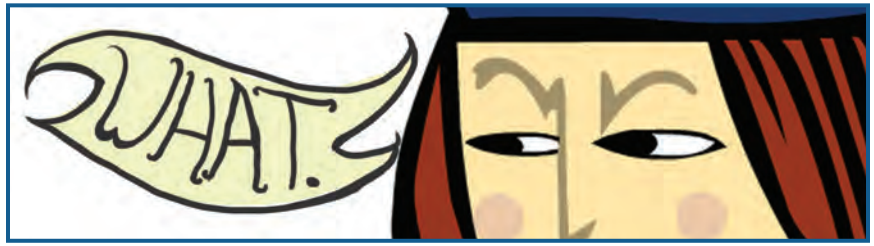

Someone from Kingopolis said something about someone from Queentopia's mother, and, well, before you know it everyone was at each other's throats over the whole thing.

Fold Here

The king and queen were dismayed and worried that their union must be renounced to save the peace.

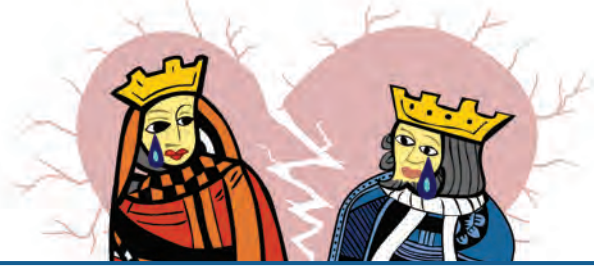

Worse, the bridge left a lot to be desired.

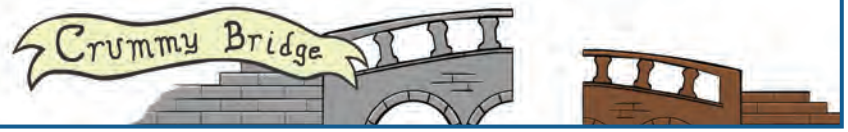

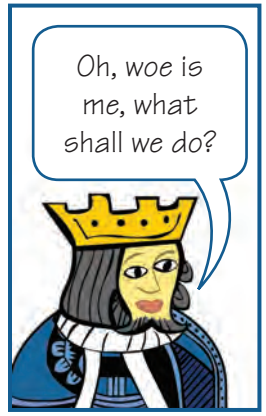

In grief, and head hung low, he noticed how terrible his feet looked.

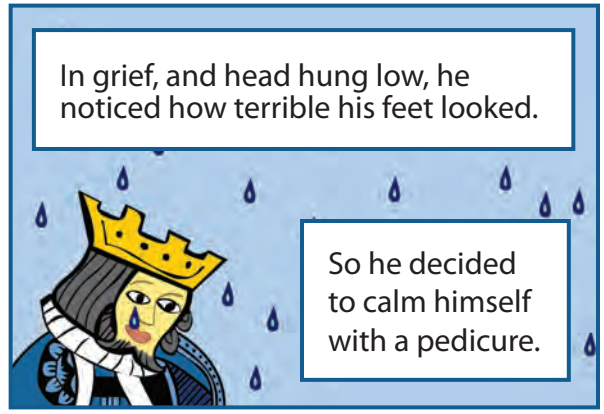

So he decided to calm himself with a pedicure.

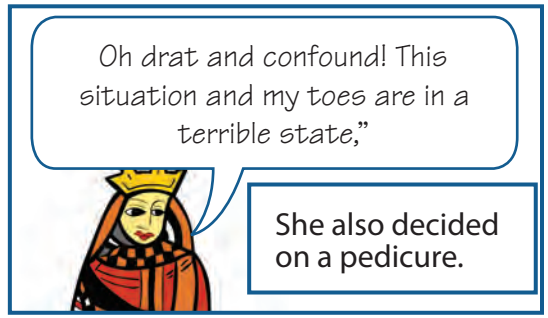

She also decided on a pedicure.

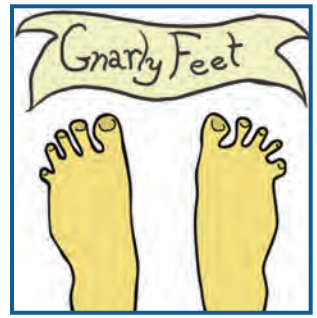

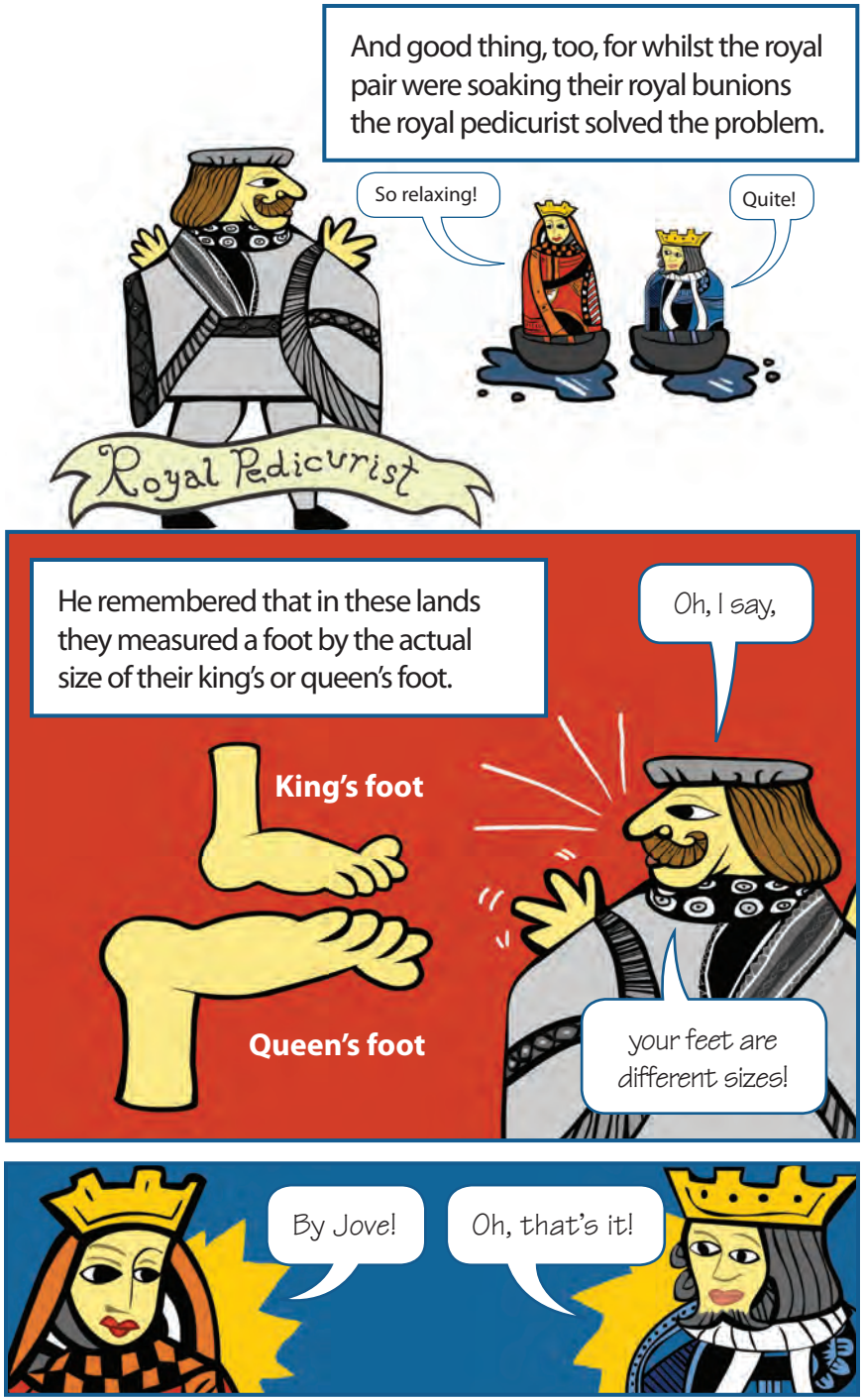
And good thing, too, for whilst the royal pair were soaking their royal bunions the royal pedicurist solved the problem.
So relaxing!
Quite!
Royal Pedicurist
He remembered that in these lands they measured a foot by the actual size of their king's or queen's foot.
Oh, I say,
King's foot
Queen's foot
your feet are different sizes!
By Jove!
Oh, that's it!

Fold Here

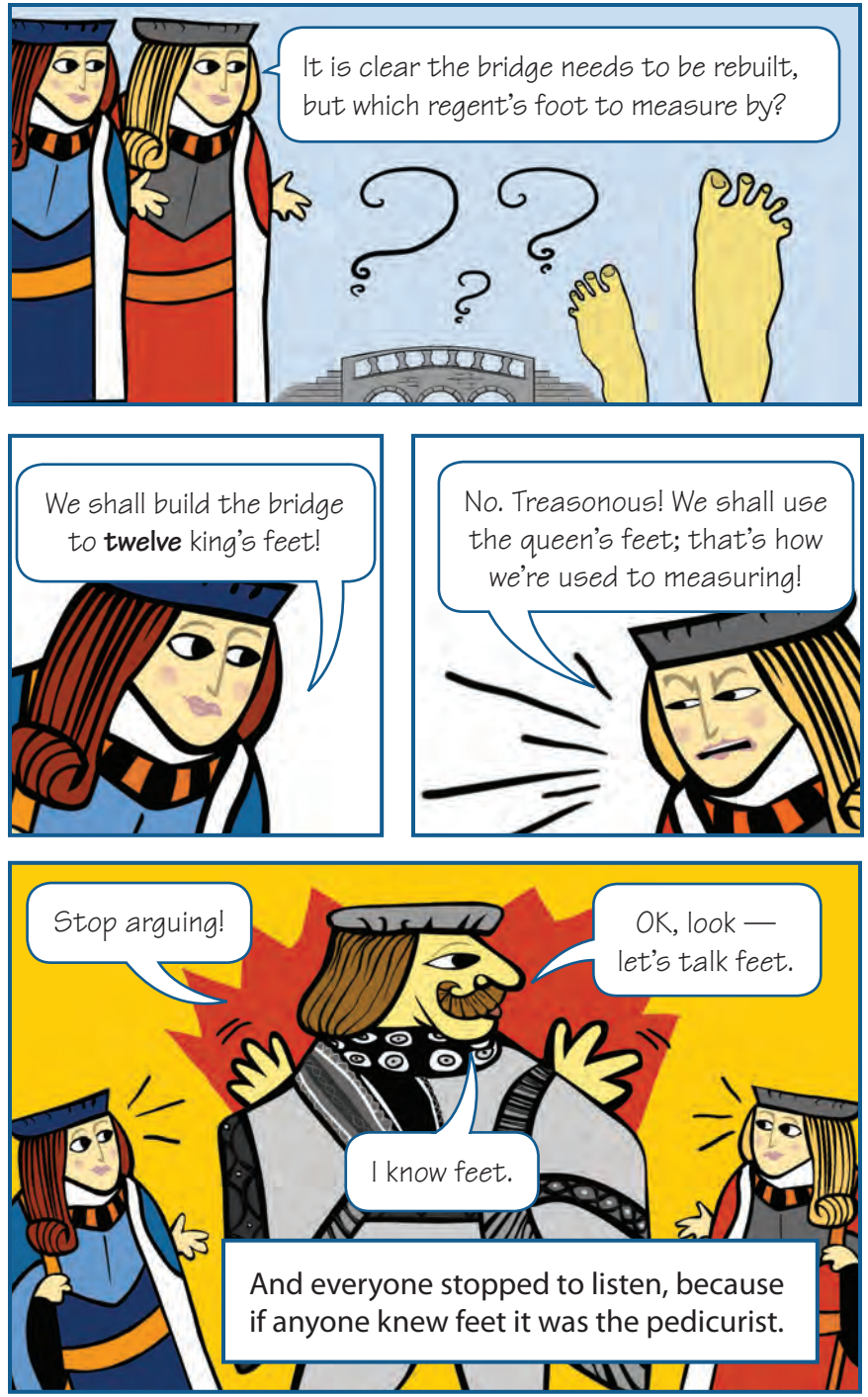
It is clear the bridge needs to be rebuilt, but which regent's foot to measure by?
We shall build the bridge to **twelve** king's feet!
No. Treasonous! We shall use the queen's feet; that's how we're used to measuring!
Stop arguing!
OK, look — let's talk feet.
I know feet.
And everyone stopped to listen, because if anyone knew feet it was the pedicurist.

We just need to know how to convert to each other's units of measurement.

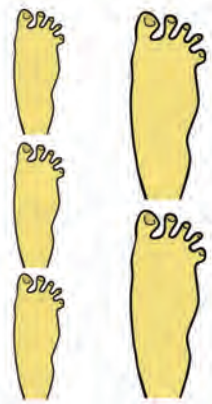

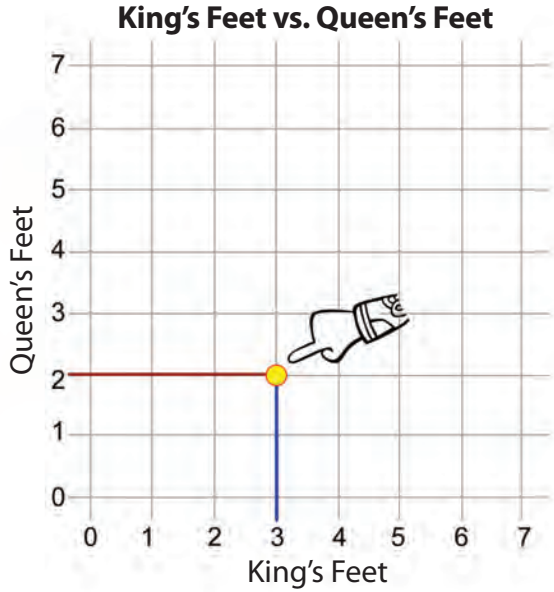

You see, **two** queen's feet is the same as **three** king's feet.

Yes, but how does that help us?

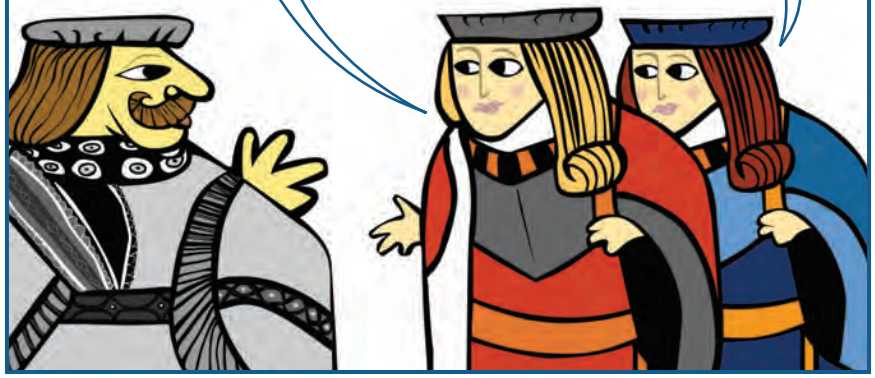

We need to know how many queen's feet is **twelve** king's feet.

Fold Here

And **four** queen's feet is the same as **six** king's feet.

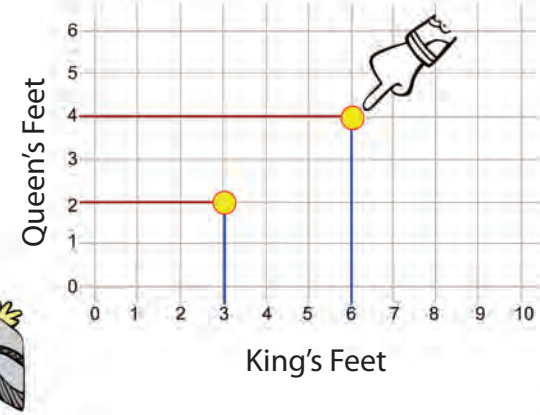

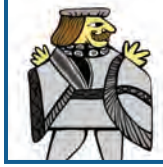

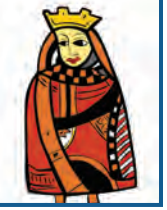

That's no help! We need to know how many king's feet is **twelve** queen's feet.

And, **six** queen's feet is the same as **nine** king's feet.

Oh that's not helpful! Why are you telling us this?

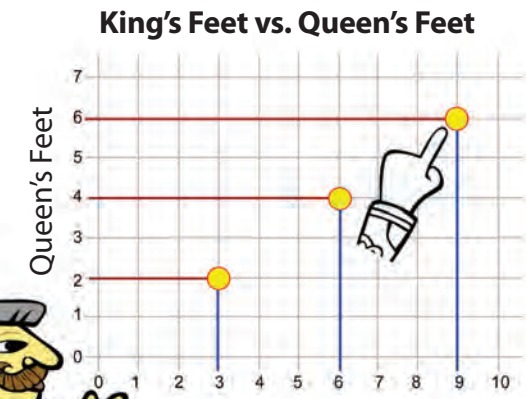

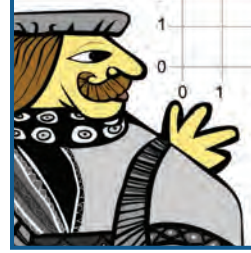

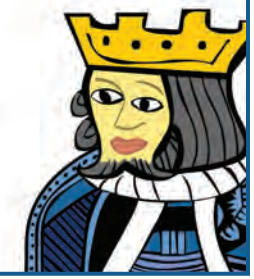

Please bear with me. Now, you see, we can plot this information on a graph.

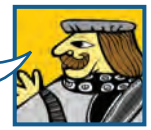

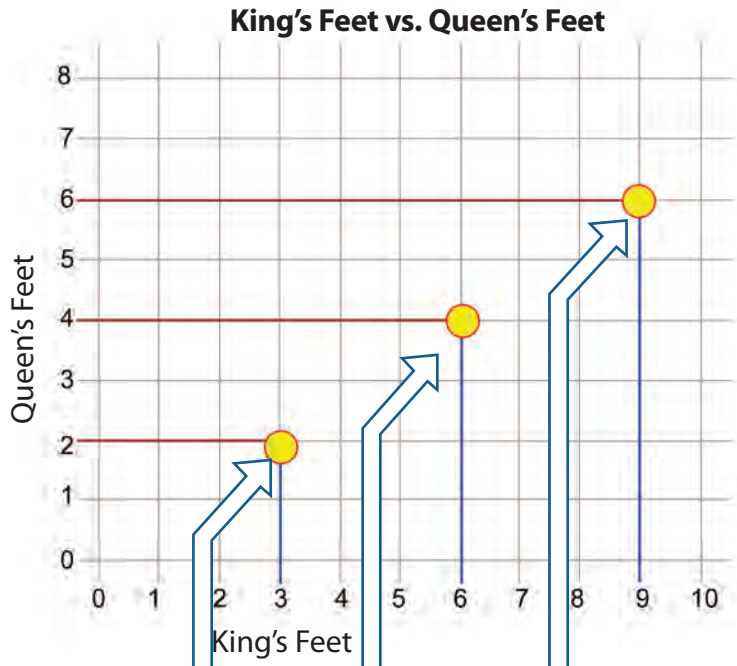

Two queen's feet equals **three** king's feet,

four queen's feet equals **six** king's feet,

and **six** queen's feet equals **nine** king's feet.

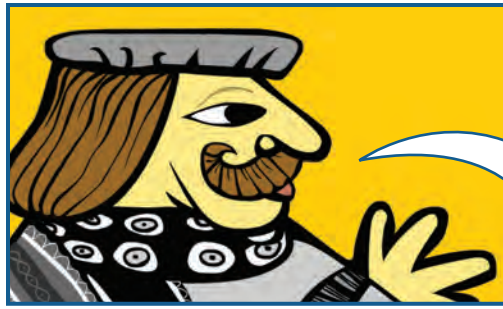

Now, your majesties, you'll see that there is a pattern here. These points actually form a straight line.

Fold Here

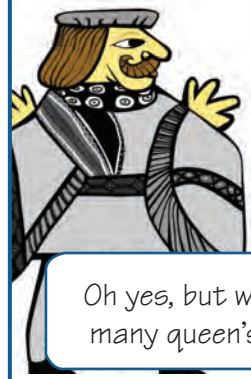

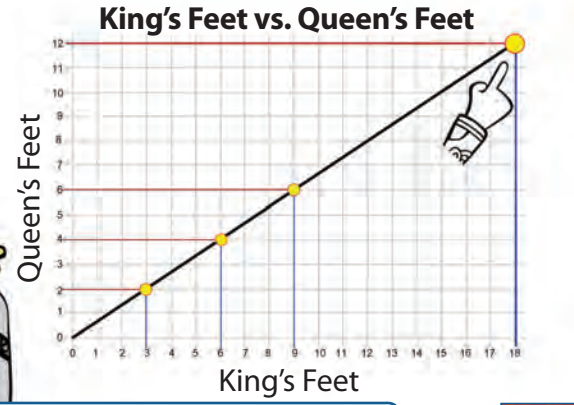

If we follow the line over to **twelve** queen's feet, we see that **twelve** queen's feet equals **eighteen** king's feet.

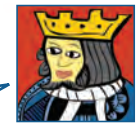

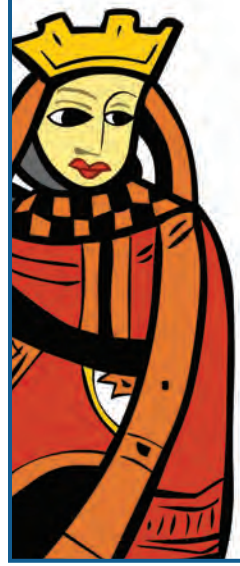

Oh yes, but what if we want to know how many queen's feet is **twelve** king's feet?

Oh, I know! Just follow the line up to **twelve** king's feet. It looks like **twelve** king's feet is the same as **eight** queen's feet.

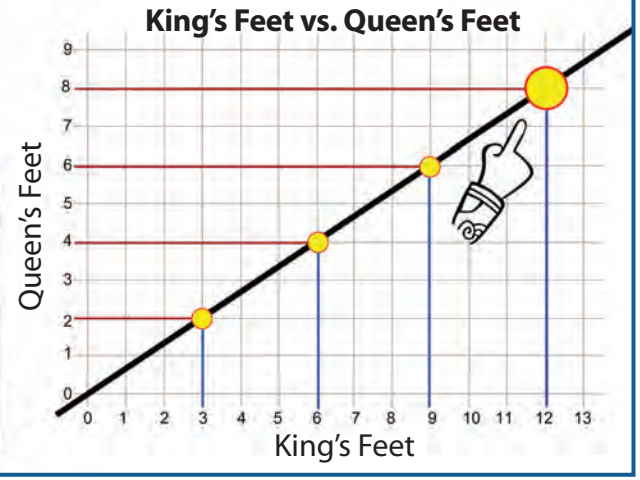

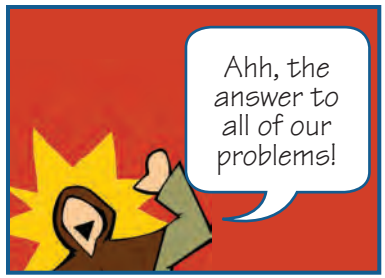

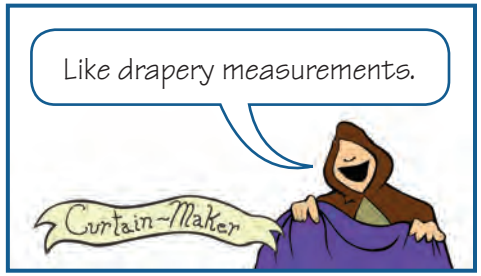

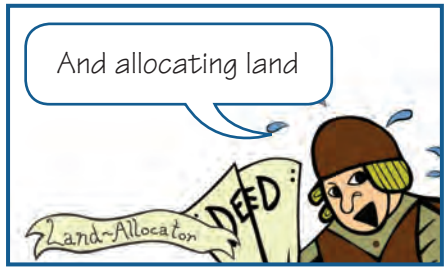

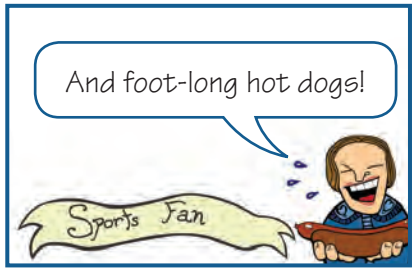

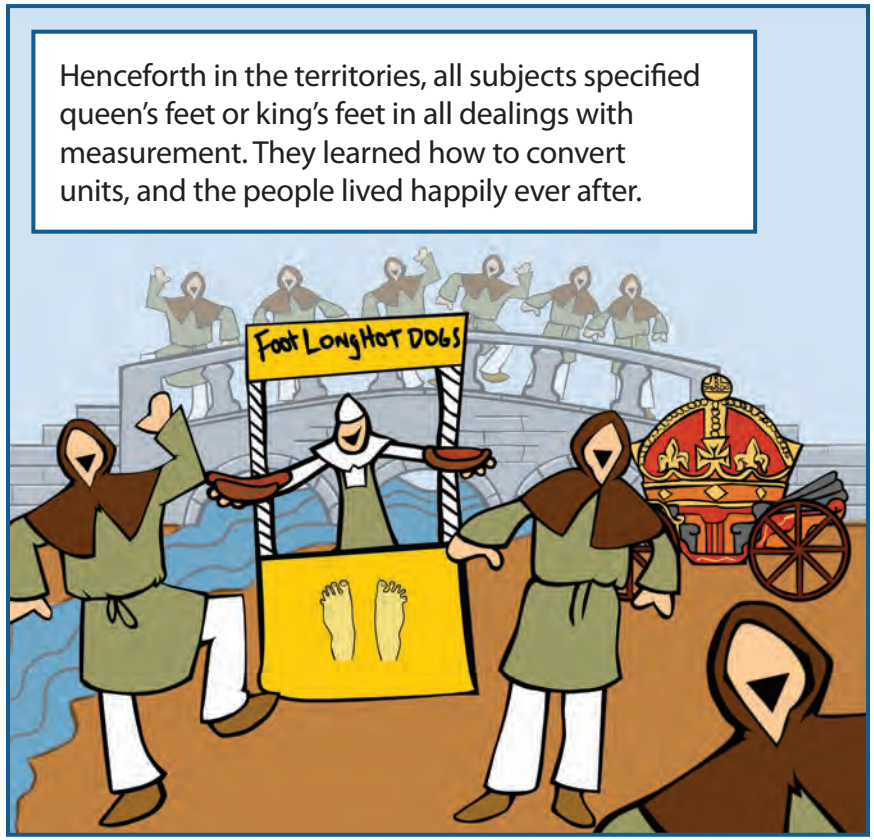

Fold Here

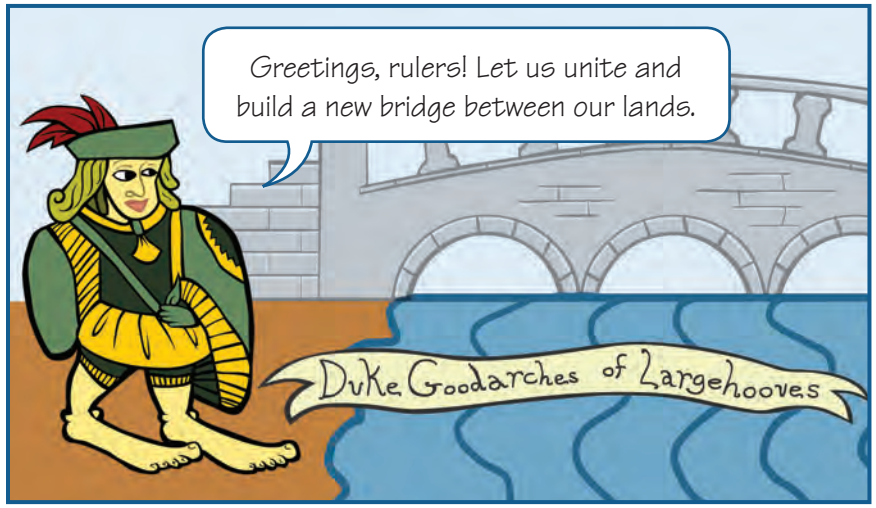

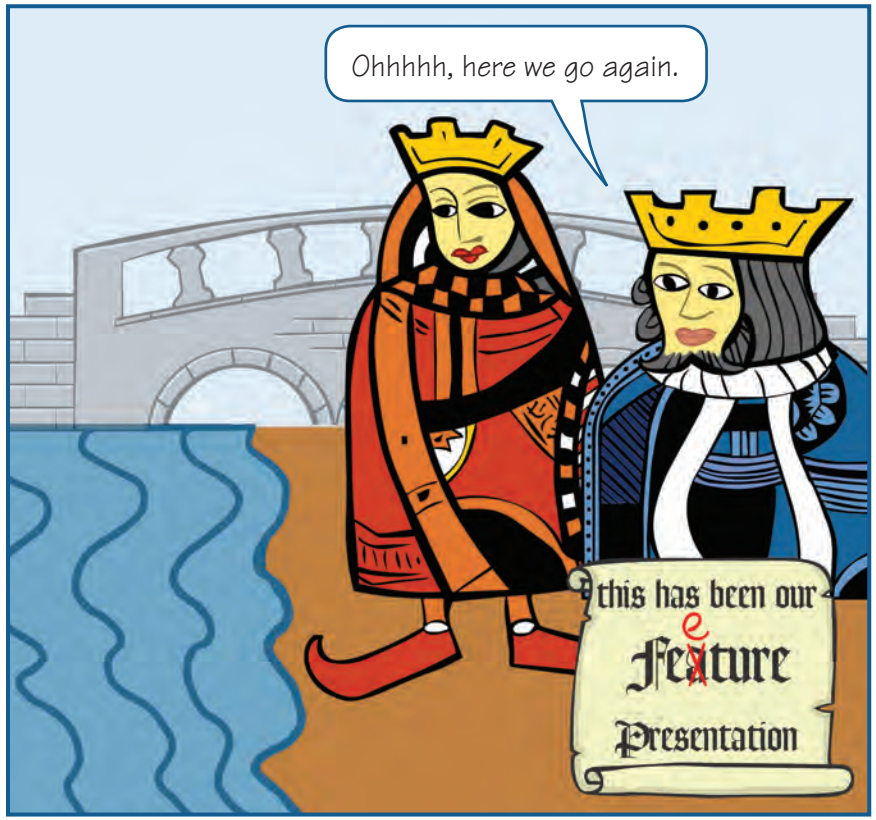

NM STATE Learning Games Lab
© 2012, NMSU Board of Regents. NMSU is an equal opportunity employer and educator. "Math Snacks" materials were developed with support from the National Science Foundation (0918794). Any opinions, findings, and conclusions or recommendations expressed in this material are those of the author(s) and do not necessarily reflect the views of the National Science Foundation.